MADRASAH ALSAGOFF AL-ARABIAH
PRIMARY ONE PLACEMENT TEST (2020 ADMISSION)
MATHEMATICS

Name:

Date: 13 APRIL 2019

INSTRUCTIONS:

1. Do not turn over this page until you are told to do so.
2. Write your answers in this booklet.
3. Follow all instructions carefully.

PAGE	MARKS OBTAINED	POSSIBLE MARKS
2		6
3		2
4		2
5		2
6		5
7		3
TOTAL		20

1. Count and write the numerals or number words.

Example

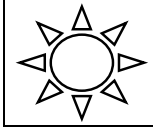	1	one

	Numeral	Word
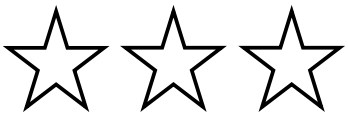		
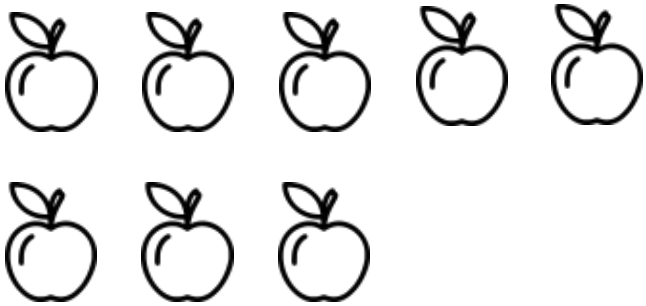		

2. Complete the following number sequence.

1	2	3	4	5	6	7			10

3(a) Count. Then tick the box that has **fewer**.

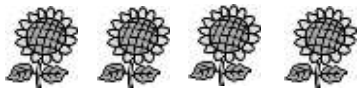	
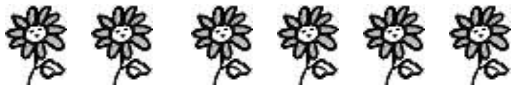	

(b) Count. Then tick the box that has **more**.

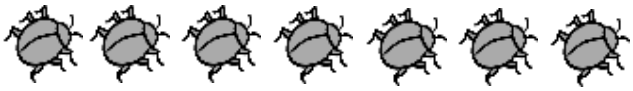	
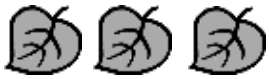	

4. Fill in the missing number in the number bond below.

(a)

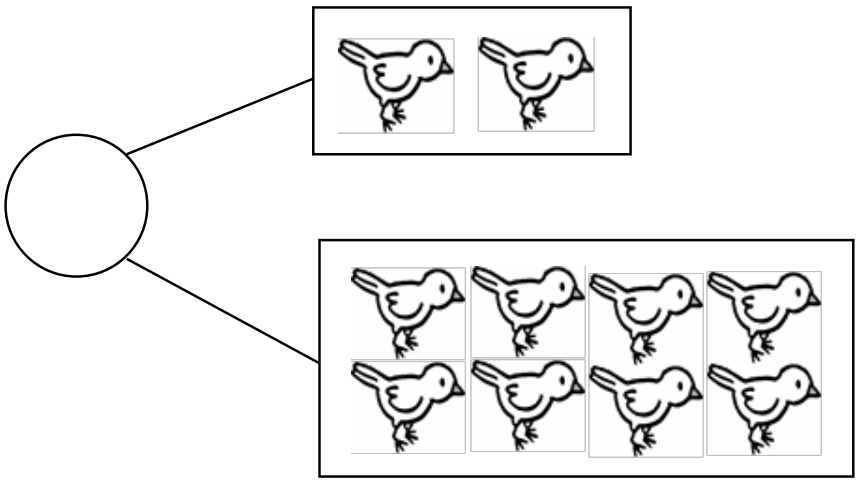

(b)

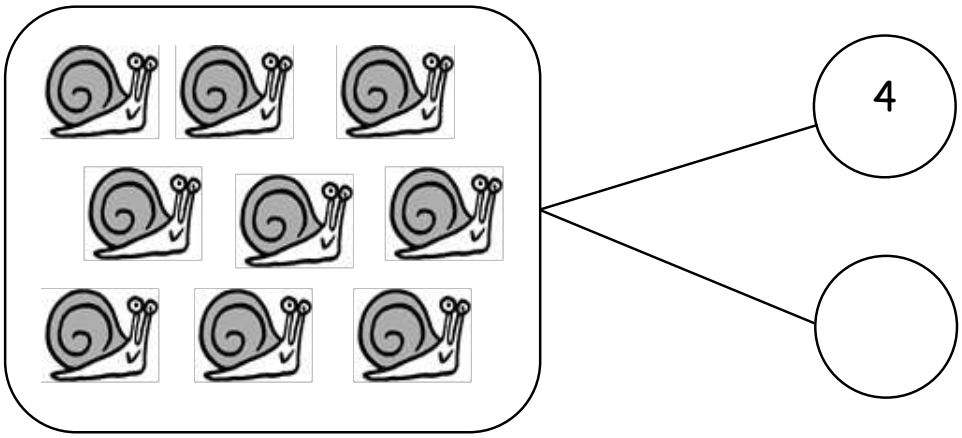

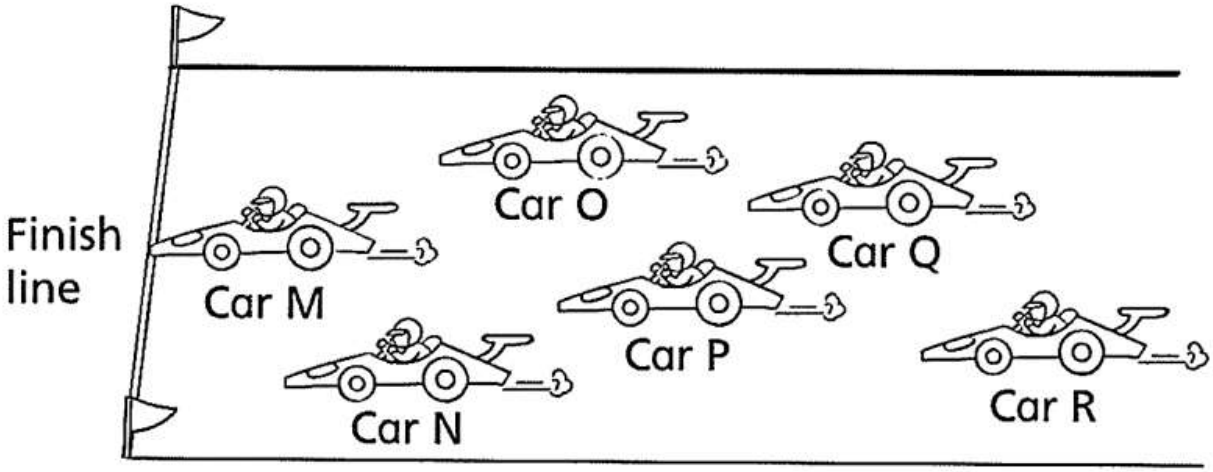

5(a) The cars reach the finish line in the following order.

Which car is the last to reach the finish line?

Car _____ is the last to reach the finish line.

(b)

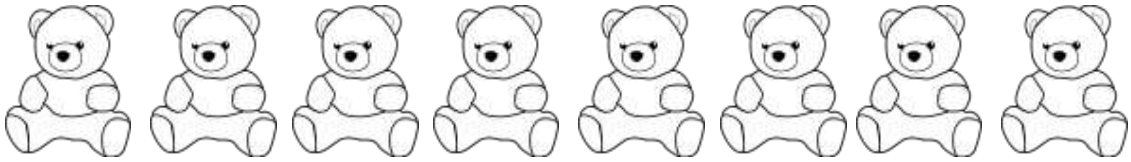

Circle the 7th bear from the right.

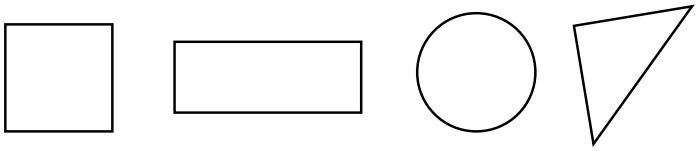

6(a) Colour the following shapes.

Circle – red
Square – blue
Triangle – green
Rectangle - purple

(b)

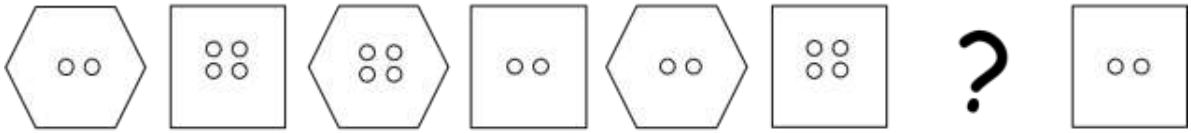

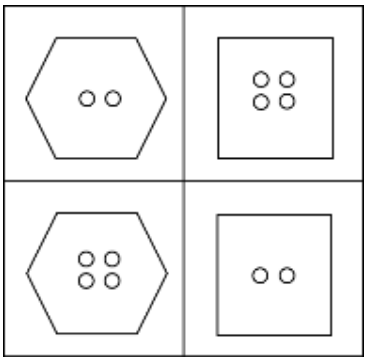

Circle the missing pattern.

7.

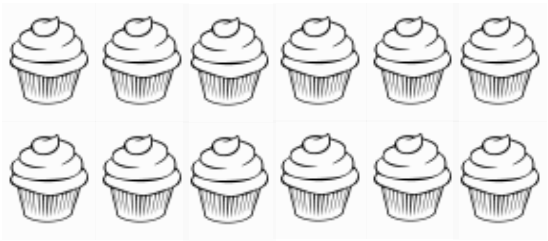

Jane baked 12 cupcakes.

She gave away 5 cupcakes.

How many cupcakes has she now?

□ ○ □ = □

Jane has □ cupcakes now.

End of Paper